Thakur Educational Trust's (Regd.)

THAKUR VIDYA MANDIR HIGH SCHOOL & JUNIOR COLLEGE

II Terminal Examination 2016-17

Subject : English

Std: V **MARKS: 80**

DATE - 30/01/2017 **Time : 2hrs 45 mins**

Q I (A) Read the following passage and do the activities : (10)

1) Fill in the blanks : (2)
   a) The _____ team was offering an equally strong resistance.
   b) No team could make a _____ during the first half hour.

The match started exactly at 11 am. The German team had adopted a novel strategy of using the Indian technique of short distance passes against the Indian team itself. They had resorted to a very aggressive play. The Indian team was offering an equally strong resistance. No team could make a goal during the first half hour. During the 32nd minute, Roop Singh scored the first goal, hitting the ball towards the goalpost from a difficult angle.

Questions:

2) What was the novel strategy adopted by the German team ? (2)
3) How did Roop Singh score the first goal ? (2)
4) Find the opposite of 'easy' from the given passage. (1)
5) Write the past tense form of 'resort'. (1)
6) Suppose you are the captain of your team, how will you motivate your teammates? (2)

Q. I (B) Read the following passage and do the activities : (10)

1) State whether the following statements are true or false : (2)
   a) They even use candles to light the house to avoid using electricity.
   b) They use a car instead of a bicycle.

George's dad is an ardent environmentalist. In fact, both his parents are convinced that modern inventions of science and technology have caused a lot of damage on the earth. They are committed to the cause of saving the planet. They use a bicycle instead of a car. There is a ban on TV and computers in their house. They don't buy things like bread and biscuits. They eat only vegetarian and home cooked food. They even use candles to light the house to avoid using electricity. Poor George has to suffer a lot of jeering and ridicule from his friends because of all this.

2) What are George's parents convinced of ? (2)
3) What is the cause they are committed to? (1)
4) Give a corresponding proper noun to the given common noun : (1)
   a) planet
5) State the gender of the following word : (1)
   a) computer
6) Frame your own sentence using the phrase : (1)
   a) a lot of
7) Write about a modern invention that has changed your life and how? (2)

Q.II (A) Read the following passage and do the activities: (10)

1) Write true or false : (2)
   a) Natural resources are of three types.
   b) Our planet is gifted with a wide range of natural resources.

Natural resources are naturally occuring substances which are considered very valuable for the survival of all living things on earth. Our planet is gifted with a wide range of natural resources. It includes water, land, forest, animals, sunlight, minerals etc. These resources are the gifts of nature. Natural resources are of two types. They are renewable and non-renewable natural resources. Renewable resources are those which can be used again and again, example- sun, water, air etc. Non-renewable resources are those which are exhaustible and cannot be replaced, example- fossil fuels, iron, uranium, petroleum, coal etc. As natural resources are of immense use we must conserve them.

2) What are natural resources? (1)
3) Frame your own sentence using the phrase : again and again (1)
4) These resources are the gifts of nature. (1)
   (Identify the subject)
5) Make a compound word using the given word : (1)
   a) earth
6) Write about non-renewable resources along with examples. (2)
7) Do you think it is important to conserve natural resources? Why? (2)

Q.II (B) Read the following passage and do the activities: (10)

1) Complete the following sentences : (2)
   a) While jumping, they aim _____.
   b) The part of the jump before the parachute is opened _____.

Skydiving is the popular name for parachuting which can be performed only under the guidance of an expert. In skydiving, parachutists jump out of aircraft and perform all kinds of movements in the air before they open their parachutes. It involves proper training for physical fitness, safety measures, gearing up of equipment etc. While jumping, they aim to touch down on a small target. In relative work, a team of parachutists link up in special formations in the air as they fall. The part of the jump before the parachute is opened or deployed is called free fall.

Skydivers need to be fit because falling down puts quite a strain on the muscles. They must also be able to withstand rapid changes of air pressure.

2) Write two things that are involved in skydiving. (1)
3) What is the popular name for parachuting ? (1)
4) Write the comparative and superlative forms of the adjectives given : (2)
   a) small _____ _____
   b) proper _____ _____
5) Write the plural form of : (1)
   a) equipment
6) Write the past tense form of the given verb : (1)
   a) put
7) Why is physical fitness important for everyone ? Explain in 3-4 sentences. (2)

Q. III (A) Read the following extract of the poem and do the activities: (5)

1) Match the columns : (1)

A	B
a) bees	i) the dawn
b) butterflies	ii) purple clover
	iii) on the lawn

Hundreds of dewdrops
to greet the dawn,
Hundreds of bees
in the purple clover,
Hundreds of butterflies
on the lawn,
But only one mother
the wide world over.

2) What examples of plentiful things does the poet give in the above extract ? (2)
3) Write the following from the extract of the poem :
a) Two pairs of rhyming words (1)
b) Two adjectives (1)

Q. III B) Read the extract of the poem and do the activities: (5)

1) Write whether the following statements are facts or imaginary: (2)

a) There is a man in the moon.

b) There are a number of stars in the sky.

The Man in the Moon as he sails the sky
Is a very remarkable skipper.
But he made a mistake when he tried to take
A drink of milk from the Dipper.

He dipped right out of the Milky Way,
And slowly and carefully filled it,
The Big Bear growled, and the Little Bear howled
And frightened him so that he spilled it !

2) Why did the Man in the Moon spill the milk? (1)
3) And frightened him so that he spilled it. (1)
(Underline the pronouns)
4) List two pairs of rhyming words from the poem. (1)

Grammar

QIV A) Do as directed : (7)

1) Mohan _____ a factory. (has, have)

(Fill in the blank with the correct form of the verb given in the bracket)

2) The fisherman saw a big _____ of fish.

(Fill in the blank with a suitable collective noun)

3) The leaves_____ on the ground. (fall)

(Fill in the blank with the past progressive form of the verb given in the bracket)

4) _____ umbrella is ____ useful thing.

(Fill in the blanks with suitable articles)

5) The children _____ in the pond. (swim)

(Write the present progressive form of the verb given in the bracket)

6) Tom's _____ is admired by all. (intelligent)

(Write the abstract noun form of the word given in the bracket)

7) Identify the kinds of sentences :

a) He lives in a big house.

b) Arrest him.

B) Identify the figures of speech. **(3)**

a) The ice was here, the ice was there, the ice was everywhere.
b) Shocked, I was.
c) He runs as fast as a hare.

Writing skills.

QV A) Write a paragraph on any one of the following topics : **(5)**

1) A rainy day
2) My school
3) The happiest day of my life.

B) Your summer vacation has just begun. Write a dialogue between you and your friend discussing your holiday plans. **(5)**

OR

Write a dialogue between you and your friend discussing about your favourite book.

C) You are facing water shortage in your neighbourhood. Write a letter to the Municipal Commissioner of your city to look into the matter and supply sufficient water. **(5)**

OR

Write a letter to your Principal requesting her to grant you leave for a week giving a reason.

D) Write a story from the given outline. Give a suitable title and write the moral of the story. **(5)**

Lion and mouse -- in forest. Lion lived in cave, mouse on tree. One day, hunters laid net under the tree -- Lion caught -- tried to free itself -- roared all night – mouse came to help. Nibbled net -- released lion -- lion grateful for kindness -- both became good friends.

All the best

Thakur Educational Trust's (Regd.)

THAKUR VIDYA MANDIR HIGH SCHOOL & JUNIOR COLLEGE

II Terminal Re-examination 2016-17

Subject : English

Std: V **MARKS: 80**

DATE – 09/02/2017 **Time : 2hrs 45 mins**

Q I (A) Read the following passage and do the activities : (10)

8) State whether the following statements are true or false : (2)
   c) The youngest son kept back twenty sacks of rice and sold five of them.
   d) The friend was welcomed with love and respect by the youngest son.

When the friend went to visit the youngest son, he, too, welcomed him with love and respect. But he said that he had a confession to make. "The sack of rice was lying with me for a long time. But then I had an idea. I often go to a neighbouring farm to help with the work. I borrowed an unused plot of land from the farmer. I exchanged the sack of rice for paddy and sowed the paddy in the plot. Fortunately the crop grew well and yielded twenty – five sacks of rice. I have kept back five of the sacks and sold twenty of them. Here's the money. If you allow, I would like to keep a part of it as a share considering the labour and money I spent to get it all done."

7) Find a word from the passage which means : (1)
   a) a statement indicating that one is guilty of something wrong
8) i) Who said to whom ? (1)
   a) "Here's the money."
9) i) How may sacks of rice did the crop yield ? (1)
10) i) Make a compound word using the given word : a) friend (1)
11) Write adjectives for the following from the passage : (2)
   a) _____ farm b) _____ time
12) Imagine you are the youngest son. Write what you will do with the rice. (2)

Q. I (B) Read the following passage and do the activities : (10)

1) Complete the following : (2)
   a) Anshuman held the plant in his hand _____.
   b) Anshuman's father brought some implements, dug around the weed and with great effort, _____.

Anshuman held the plant in his hands and gave it a tug. The weed didn't move at all. He pulled harder and harder but to no avail. "I can't get this out!" exclaimed Anshuman. "It has gone deep into the soil." So then his father brought some implements; they dug around the weed and with great effort, pulled it out. When they were returning home after the hard work, Anshuman's father mentioned, "Habits are like weeds. The longer you allow them to grow, the harder it is to uproot them. It is wise to get rid of them when it is easy to do so." Anshuman realized the truth in his father's words. Throughout his life, he never forgot that early morning walk, on the farm with his father.

9) Use the following phrase in your own sentence : (1)
   i) to no avail
10) Write the correct adjectives of comparison : (1)
   i) _____ harder _____
11) Why could Anshuman not uproot the weed ? (1)
12) State whether the following group of words is a sentence or a phrase : (1)

b) get rid of

13) Change the gender :

(1)

b) father

14) Write the plural of : a) life

(1)

15) Mention some good habits which you should follow every day.

(2)

Q.II (A) Read the following passage and do the activities: (10)

8) Choose the correct option and complete the sentence : (2)

i) The rats of Hamelin were _____.

a) silent b) noisy

ii) The people if Hamelin were _____.

a) unhappy because of rats b) always unhappy

Hamelin was a small town in Germany, and the river Weser runs on the south side of the town. It was a beautiful town but the people of Hamelin were unhappy. The town was full of rats and they were huge and ferocious. They attacked dogs, they killed cats, stole food and bit sleeping babies. They destroyed people's clothes and made a lot of noise.

The unhappy townspeople went to the Mayor. "You must think of a plan to kill these rats. If you don't, we will send you away and choose a new Mayor," they threatened. The anxious Mayor sent his officials far and wide to find a solution.

(1) What did the rats in the town of Hamelin do? (2)

(2) i) Underline the adjectives : (1)

a) The town was full of rats and they were huge and ferocious.

(3) i) Write the abstract noun form of the given word : (1)

a) solve

ii) Give the past tense of : a) plan (1)

iii) Fill in the blanks with the future tense form of the word given in brackets: (1)

a) The rats _____ the people's clothes. (destroy)

(4) If you are the Mayor what precautions will you take to stop the rats from attacking your town ? (2)

Q.II (B) Read the following passage and do the activities: (10)

8) Cross out the wrong word : (2)

a) Adults like news more than children / doctors.

b) Before television was invented, people listened to messengers / radios.

Adults like reading or listening to news. Why? What do they want to find out? News gives them information on the good and bad things happening around the world. They get to know the decisions the government makes. They get to know if there is trouble in any part of the country, how the weather is going to be, what the celebrities say or do and much more.

Long ago before the radio was invented, people used to read the news in the news paper. When radio was invented, people heard the news. When television was invented, they saw as well as listened. As news programmes are popular, some channels show only news. News channels also show a programme called chat shows.

9) Why do adults like reading or listening to news? (2)

10) i) Give a corresponding proper noun to the given common noun : a) newspaper (1)

ii) Identify the subject : (1)

a) News channels also show a programme called chat show.

iii) Underline the verbs : (1)

a) When radio was invented, people heard the news.

iv) Write whether the following is a countable noun or uncountable noun : (1)

a) news

11) Should children cultivate the habit of reading news-Papers? State your views. (2)

Q. III (A) Read the following extract of the poem and do the activities: (5)

1) Match the columns : (1)

A	B
a) night	i) golden hours
b) days	ii) tears
	iii) stars

Count your garden by the flowers;
Never by the leaves that fall;

Count your days by golden hours;
Don't remember clouds at all.

Count the nights by stars, not shadows;
Count your life by smiles, not tears;

And with joy on every birthday,
Count your age by friends, not years.

2) i) How should you count the richness of your garden ? (1)

ii) From the extract find the antonym for the given word : a) sorrow (1)

3) Pick out two pairs of rhyming words from the poem. (2)

Q. III B) Read the extract of the poem and do the activities: (5)

1) Choose the correct option : (1)

a) There is only one _____ the wide world over. (sister/ mother)

b) The poet finds hundreds of bees in the _____ clover. (purple/ white)

Hundreds of dewdrops
to greet the dawn,
Hundreds of bees
in the purple clover,
Hundreds of butterflies
on the lawn,
But only one mother
the wide world over.

2) i) What examples of plentiful things does the poet give? (1)

ii) In the poem where do you find butterflies? (1)

3) Give rhyming words of your own for : a) wide (1)

4) Write any two things you will do to show your love for your mother. (1)

Grammar

QIV A) Do as directed : (7)

1) She _____ (lives) in Mumbai now.

(Change the sentence into present progressive tense)

2) Harsh paid for the pizza and ate it _____. (itself / himself)

(Choose the correct pronoun)

3) What a long drive!

(Identify the kind of sentence)

4) _____ university library is ____ excellent place to study.

(Fill in the blanks with suitable articles)

5) The clock _____ (show) the right time.

(Fill in the blank with the present tense form of the verb given in bracket)

6) The wedding _____ had beautiful photographs.

(Fill in the blank with a collective noun)

7) The <u>son-in-law</u> had a meeting with the <u>lady</u>.

(Change the underlined words into plural)

B) Identify the figures of speech: **(3)**

1) He appeared so thankful to the staff, thankful to all the parents.
2) Who can bring a clean thing out of an unclean?
3) Into the room ran the lady.

<u>Writing skills.</u>

QV A) Write a paragraph on any one of the following topics : **(5)**

1) My school
2) Cleanliness
3) A Rainy Day

B) You met Santa Claus at a toy-store and got a chance to talk to him. Write a Dialogue on the same. **(5)**

OR

Write a dialogue between you and your friend describing the Annual day that was held in your school recently.

C) Write a letter to the librarian of your school requesting her to issue a story book. **(5)**

OR

Write a letter to the Principal of your school requesting her to grant you leave for a week giving a reason.

D) Write a story from the given outline. Give a suitable title and write the moral of the story. **(5)**

A milk-maid returning home after milking her cows—starts dreaming on her way – thinks she will make cream and butter out of the milk – sells them – buy eggs – eggs hatch – have a poultry farm – sell the fowls – get money – buy fine dress – boys will admire her – she will turn them away by tossing her head – tosses her head – milk tumbles down – pot is broken – all milk is spilt.

All the best

Thakur Educational Trust's (Regd.)

THAKUR VIDYA MANDIR HIGH SCHOOL & JUNIOR COLLEGE

II Terminal Re-examination 2016-17

Subject : Mathematics

Std: V **MARKS: 80**

DATE - 14 / 02 / 2017 **Time : 2 hrs 45 mins**

Q.I A) Define **(5)**

1) Perimeter
2) Pattern
3) Improper fraction
4) Diameter
5) Unlike fraction

B) Solve (any 5) : **(5)**

1) Write the prime numbers from 61 to 70

2) If 3 is the first triangular number, find the third one.

3) 4.58 m = _____ m _____cm.

4) Write all the composite numbers between 11 and 20.

5) Write how many rupees and how many paise of ₹ 38.4

6)

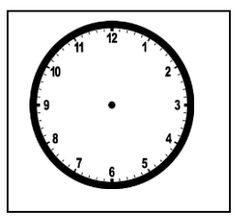

Look at the hour hand, minute hand and the second hand of the clock and write the time.

Q II) Solve the following (any 7) **(14)**

1) Find the perimeter of the figure given below.

2) Complete the following table:

Radius	8 cm		5 cm	
Diameter		32 cm		14 cm

3) Add : $\frac{4}{9} + \frac{2}{9} + \frac{1}{9}$

4) Convert the following into decimals and subtract them :
Six and a half meters from sixteen and a quarter meters.

5) Subtract : $\frac{3}{6} - \frac{2}{12}$

6) Add : 74.4 cm – 3. 8 cm

7) A ribbon is 5 meters long. Cut it into 50 cm pices. Find out how many pices canbe made.

8)

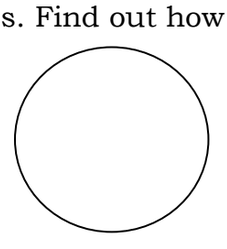

Look at the diagram and name the points:
   a) Points in the interior of the circle.
   b) Points on the circle.

QIII) Solve the following: (any five) **(15)**

1) Compare the following fractions : $\frac{5}{10}$ and $\frac{6}{15}$
2) Draw a circle of any radius. Show one diameter, one radius and one chord on that circle & name them.
3) Find all the factors of the number 48
4) Find the area of the rectangle with length 30 cm and breadth 24 cm.

5) Write the formulas :

a) Perimeter of a square = _____

b) Radius = _____

c) Perimeter of a triangle = _____

6) Find the area of the given figure by counting the number of unit squares
(Note : 1 square = 1 cm)

a b c

QIV) Solve the following :(any 4) **(16)**

1) Add : $\frac{3}{7} + \frac{4}{8}$
2) a) 7 hours 15 min + 1 hour 50 min.

b) Convert the following into decimals and add them. Five and three quarter rupees and three and a half rupees.

3) Write the place values of the digits of the decimal numbers in the place value chart:

Number : 682.1

Digit	6	8	2	1
Place				
Place value				

4) a) Subtract – 8 hours 10 min – 4 hour 36 min

b) Is 10 a factor of 68 ? (answer the following)

5) a) Draw the hands of the clock to show the time quarter past five.

b) Fill in the boxes :

i) 1 minute = ☐ seconds

ii) 4° clock in the evening = ☐ p.m.

QV) Solve the following : (any 5) **(25)**

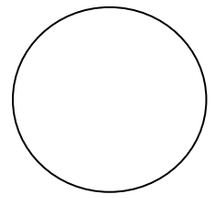

1) a) i) Write the names of the two arcs having end points – P, Q and M, N

ii) Name the center of the circle.

b) Compare the fractions and write the sign > or < between them.

i) $\frac{6}{13}$ ☐ $\frac{9}{13}$ ii) $\frac{11}{25}$ ☐ $\frac{20}{25}$

2)

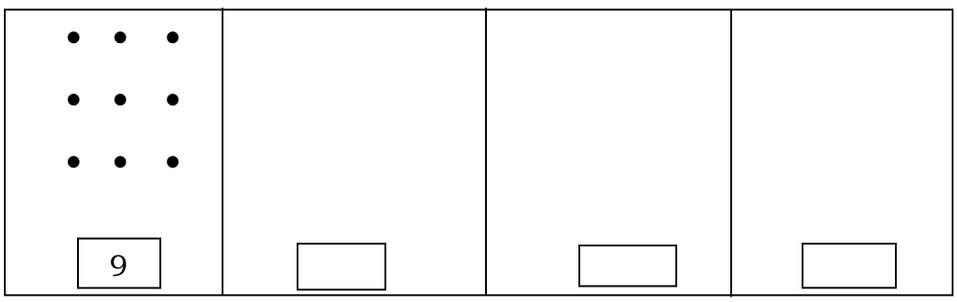

a) Draw the correct number of dots for the next three square numbers and write the square number in the boxes.

b) Write four three digit numbers which are multiplies of 10.

3) a) A bank is open for business from 8:30 in the morning to 5:40 in the afternoon. How long is it open ?

b) Out of the number 8960, 4355, 2632, 5611, 385, 7088, 6544, 89010, write the numbers divisible by 5.

4) Complete the following :

i) 13 x 3 = _____

ii) 4 x 6 = _____

iii) 18 x 6 = _____

iv) 5 x 7 = _____

v) 21 x 4 = _____

vi) 22 x 4 = _____

vii) 19 x 2 = _____

viii) 10 x 9 = _____

ix) 12 x 8 = _____

x) 23 x 5 = _____

5) The side of a square field is 45 m. Find the cost of fencing the field with three rounds of wire at ₹ 20 per meter.

6)

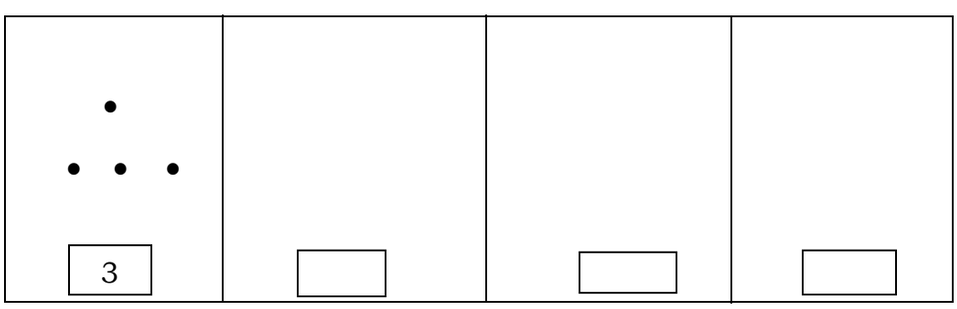

a) Draw the correct number of dots for the next three triangular numbers and write the triangular number in the boxes.

b)

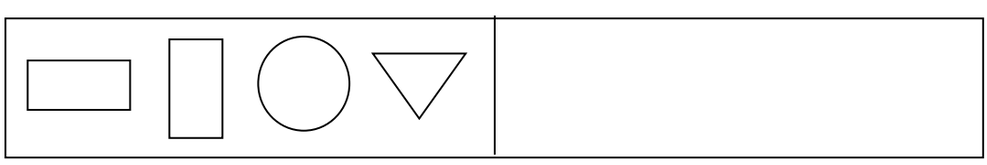

Look at the pattern and complete the design:

All the best

Thakur Educational Trust's (Regd.)

THAKUR VIDYA MANDIR HIGH SCHOOL & JUNIOR COLLEGE

II Terminal Examination 2016-17

Subject : Mathematics

Std: V **MARKS: 80**

DATE - 02 / 02 / 2017 **Time : 2 hrs 45 mins**

Q.I A) Define **(5)**

6) Prime number
7) Perimeter
8) Chord
9) Improper fractions
10) Pattern

B) Solve (any 5) : **(5)**

1) 4.58m = _____m _____ cm

2) _____ is neither a prime nor composite number.

3) 1 minute = _____ seconds.

4) $\frac{20}{8} - \frac{11}{8} = \frac{\square}{\square}$

5) Area of the rectangle = _____ X _____.

6) Diameter = 2 X _____.

Q II) Solve the following (any 7) (14)

1) Find the perimeter of a rectangle whose length is 23cm and breadth is 15 cm.

2) Add : 2 hrs 49 mins + 4 hrs 20 mins.

3) Write the time in 24 hour clock system.

a) 4 : 15 a. m. = _____ b) 10 : 30 p. m. = _____

4) Find the part of the following number equal to the give fraction.

$\frac{2}{5}$ of 45

5)

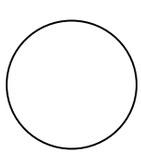

Observe the given figure and write the names of the two arcs having the given end points.

a) end points L , N

b) end points M ,O

6) Write all the numbers from 155 to 200 which are divisible by 10.

7) Find the perimeter of the square with side 24cm.

8) Add : a) $\frac{4}{9} + \frac{2}{9}$ b) $\frac{3}{15} + \frac{4}{15}$

QIII) Solve the following: (any five) **(15)**

1) Write the following fractions and mixed fractions in decimal form :

a) $\frac{97}{100}$ b) $95\frac{2}{10}$ c) $7\frac{71}{100}$

2) Draw the clock to show the time :

a) 10 minutes past 11.

b) Quarter to 3.

3) Find the areas of the given figures by counting the number of unit squares:

a b c

4) Draw a circle of any radius. Show one diameter , one radius , and one chord on that circle and name them .

5) Subtract the following :

$\frac{2}{8} - \frac{3}{16}$

6) Wasim has 900 sheets of marble paper. How many scrap books he can make of 10 sheets each ?

QIV) Solve the following :(any 4) **(16)**

1. a) Write the test of divisibility by 2 with examples.

   b) Find all the factors of 44.

2. a) Add : 16.2 + 34.05

   b) Subtract : 49.07 - 26.90

3. a) Complete the following table:

Radius		7 cm		3 cm
Diameter	4 cm		8 cm	

   b) Find the area of the square with side 12cm.

4. a) Out of the numbers 8960, 2632, 385, 6544, 8900,355. Write the numbers divisible by 5.

b)

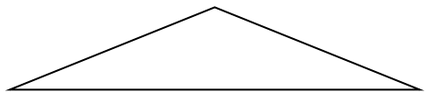

Find the perimeter of the given figure:

5. Write the following decimal fractions in words:

a) 39.091
b) 74.08
c) 18.72
d) 24.1

QV) Solve the following : (any 5) **(25)**

3) a) Write the place values of the digits of the decimal numbers in the place Value chart:

Number : 94.5

Digit	9	4	5
Place			
Place value			

b)

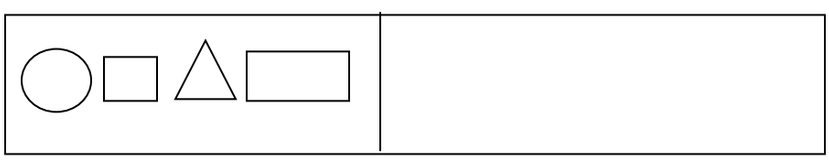

Look at the pattern and complete the design:

2) a) Classify the given numbers into prime and composite number :

41, 48, 64, 5, 31, 99,

b) Write the following fractions as decimal fractions:

i) Fourteen and a half

ii) Three and a quarter

3) The length of a rectangular field is 110 m and its breadth is 90 m. A woman goes around the field twice, how many meters does she walk ?

4)

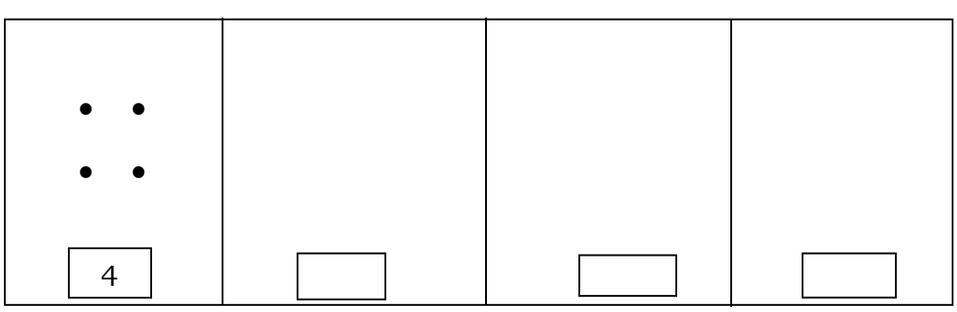

a) Draw the correct number of dots for the next three square numbers and write the square number in the boxes.

b) Write how many rupees in decimal form

i) 42 rupees 40 paise

ii) 920 paise

5) Fill in the blanks:

i) 22 x 3 = _____

ii) 5 x 6 = _____

iii) 14 x 6 = _____

iv) 6 x 9 = _____

v) 10 x 5 = _____

vi) 12 x 2 = _____

vii) 15 x 3 = _____

viii) 13 x 4 = _____

ix) 20 x 9 = _____

x) 15 x 7 = _____

6) Answer the following:

a)

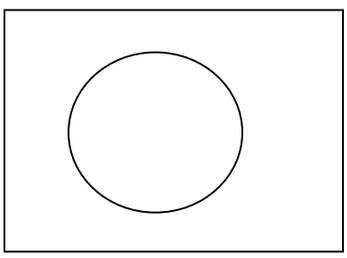

i) Points in the interior of the circle.

ii) Points in the exterior of the circle.

iii) Points on the circle.

b) Draw a circle of the radius 3 cm & label it.

All the best

Thakur Educational Trust's (Regd)
THAKUR VIDYA MANDIR HIGH SCHOOL & JUNIOR COLLEGE
II Terminal Re- examination 2016-17
Subject: EVS - I

Std:V **Marks: 48**
Date: 10.02.2017 **Time : 2 hrs.**

QI A) Fill in the blanks: (5)

1) _____ is an important factor for every environment.
2) Natural fertilizers are called _____.
3) Marshy or low-lying areas are filled to _____ the land.
4) Areawise, Maharashtra is the _____ largest state of India.
5) A famine is a _____ disaster.

B) Match the columns: (4)

A	B
1) Birds	a) Flamingos
2) Coffee plantation	b) Bedsheets
3) Mayani	c) Grasshopper
4) Solapur	d) Kerela

QIIA) Write whether the following statements are true or false. If false, rewrite after correcting it : (5)

1) Overuse of computers leads to diseases of stomach.
2) Nature cannot quench man's greed.
3) The Sahyadri mountains are located in Andhra Pradesh.
4) Microorganisms form part of the environment.
5) There is only one way of farming.

C) Name the following : (6)

1) Cotton-wool like fibrous growth on chapati.

2) Smallest state in India.

3) The main support of all food chains.

4) Means by which the artificial satellites are launched into space.

5) World famous lake in Maharashtra.

6) Gas used by plants to prepare their food.

B) Answer in one sentence: (any 6) (6)

1) How does a balanced personality develop?

2) What is biodiversity?

3) What is a sanctuary?

4) What are preservatives?

5) Which part of India is called the Indian Peninsula?

6) What is desire?

7) Whose lives are endangered due to pollution?

8) Which satellites are used in India for communication.

C) Distinguish between the following water purification process : (4)

Settling and Filtration

QIII A) Give reasons for the following: (any 3) (6)

1) The number of wild animals are falling day by day.
2) It is necessary to prevent pollution.
3) Leftover food prepared for one meal is stored in a refrigerator.
4) It is necessary to stop rain water.
5) An injury from the outside of the body does not at once cause damage to internal organs.

B) Answer the following questions in brief (any 3) (6)

1) What should all of us resolve about the environment ?
2) What conditions prevail during a famine ?
3) Write down the educational uses of mass media.
4) What are the harmful effects of anger ?
5) What is done to avoid damage to the crops ?

C) Draw a chart showing the following food constituents : (6)

1) Proteins (Any two)
2) Fats (Any two)
3) Vitamins (Any two)

ALL THE BEST

Thakur Educational Trust's (Regd)
THAKUR VIDYA MANDIR HIGH SCHOOL & JUNIOR COLLEGE
III Terminal Examination 2015-16
Subject: EVS - I

Std:V **Marks: 48**

Date: 01.04.2016 **Time : 2 hrs.**

QIA) Fill in the blanks: (6)

1) _____ have their own light.
2) Kangaroos are found only in _____.
3) Squirrels store _____.
4) The lower end of the alimentary canal is the _____.
5) Energy in the form of motion is called _____ energy.
6) Soon after a baby is born, she is given the _____ vaccine.

QIB) Match the column: (3)

A	B
1) Asteroids	a) icebergs
2) Blocks of floating ice	b) preservative
3) Mot	c) mars and jupiter
4) Vinegar	d) mosquito bite
5) Malaria	e) legal offence
6) Spitting	f) oxen

QIC) Write whether True or False. Correct the false statements: (5)

1) Intestinal diseases spread through air.
2) We can see rocks split apart by the tree roots.
3) Foodstuffs get warmth when put in a fridge.
4) Our height increases from birth till we are about 18 years old.
5) We cannot live a wholesome life if we take care of our health.

QIIA) Classify the following into solid, liquid and gas: (3)

(wood, nitrogen, petrol, rangoli, smoke, milk)

Solid	Liquid	Gas

B) Name the following : (6)

1) Any two types of irrigation

2) Any two digestive glands

3) Any two sources of water

QIIC) Answer in one sentence: (any 5) (5)

1) What is meant by circulation of blood?
2) What is meant by physical growth?
3) What is an infectious disease?
4) What is meant by energy?
5) What is a gland?
6) Why is spitting in a public place banned?

QIIIA) Answer in Brief: (any 3) (6)

1) Distinguish between small intestine and large intestine.
2) How does our personality grow?
3) What care is taken in case of tuberculosis?
4) What is to be done to stay away from addictions?

QIIIB) Give reasons for the following: (any 2) (4)

1) The mouth and nose is to be covered while coughing or sneezing.
2) Pollution and epidemic of infectious diseases are threats to community health.
3) We should not allow puddles of water to stand in our surroundings.

QIII C) Define (any 2) (2)

1) Digestive juice
2) Vaccination
3) Heredity

QIVA) Use your brain power and write the answer: (2)

1) Why do we sometimes choke suddenly while eating?

QIVB) Draw neat and labelled diagrams: (6)

i) Digestive system
ii) Three states of water

ALL THE BEST

ठाकुर विदया मंदिर हायस्कूल एण्ड ज्युनियर कॉलेज
द्वितीय सत्र परीक्षा –2016.17

विषय – हिन्दी | अंक – 80
दिनांक : 03 .02.2017 | कक्षा – पाँचवी | समय : 2 घंटे 45 मिनट

प्र. 1पठित गद्यांश के आधार पर नीचे दिए गए प्रश्नों के उत्तर लिखिए : 5

एक दिन पनघट पर तीन स्त्रियाँ पानी भर रही थी। वे अपने – अपने लाडले के गुणों का बखान कर रही थीं। एक बोली, "बहन! मेरा सपूत बडा विद्वान है। जब से शहर से पढकर आया है, चारों ओर उसकी धूम मची हैं। बडे – बडे ग्रंथ पढ लेता है। आकाश के तारों को देखकर उसके नाम बता देता है। देश विदेश की सभी बातों का उसे पता है। दूसरी ने जोश में झट से आगे बढकर कहा, "अरी सखी! मेरे लाल जैसा बली तो दस पाँच गाँवों में देखने को भी नहीं मिलेगा। पाँच सौ दंड बैठक वह रोज सुबह लगाता है। बडे – बडे पहलवान तक उसका मुकाबला करने से घबराते हैं।

प्र Iनिम्नलिखित प्रश्नों के उत्तर एक – एक पूर्ण वाक्य में लिखिए ।

अ) स्त्रियाँ किसके गुणों का बखान कर रही थी ? 1

ब) कौन बडे – बडे ग्रंथ पढ लेता है ? 1

प्र II. रिक्त स्थानों की पूर्ति कीजिए :

अ) एक दिन _____ पर _____ पानी भर रहीं थीं। 1

ब) मेरे लाल जैसा _____ तो दस पाँच _____ में देखने को भी नहीं मिलेगा। 1

प्र III सही विधान के सामने [√] का और गलत विधान के सामने [x] का निशान लगाओ। 1

अ) पहली स्त्री का पुत्र आकश के तारों के नाम बता देता है। [ ]

ब) दूसरी स्त्री का पुत्र खेती का काम करता है। [ ]

प्र. 2पठित गद्यांश के आधार पर नीचे दिए गए प्रश्नों के उत्तर लिखिए : 5

कुछ दिन बाद पानी बरसा। पानी और धूप पाकर बीज में अंकुर फूटा। कुछ दिन वहाँ एक बकरी आई। कोंपलें देखकर उसके मुँह में पानी भर आया। वह उन्हें खाने चली। तब कोंपले ने कहा
" रूकी रहो, रूकी रहो, जड को गहरे जाने दो। पानी, खाद खाने दो, तब मुझे तुम खाना. " बकरी यह सुनकर में – में करती चली गई।

प्र I निम्नलिखित प्रश्नों के उत्तर एक – एक पूर्ण वाक्य में लिखिए ।

अ) क्या पाकर बीज में अंकुर फूटा ? 1

ब) कोपलें देखकर किसके मुँह में पानी भर आया ? 1

प्र II निम्नलिखित वाक्य किसने – किससे कहे है ? 1

1) "जड को गहरे जाने दो।"

प्र III समानार्थी शब्द लिखिए। 2

1) कोंपल 2) जल

प्र. 3.अ]निम्नलिखित प्रश्नों के उत्तर एक – एक पूर्ण वाक्य में लिखिए । 5

1)मंत्री जगतराम ने राजा से क्या विनती की ?

2) खेत की खुदाई करने पर क्या नही मिला ?

3) बडे भाई के छोटे भाई की मदद का क्या कारण था ?

4) जोतीबा कौन थे ?

5) आदर्श गाँव में सफाई की क्या व्यवस्था थी ?

ब] रिक्त स्थानों की पूर्ति कीजिए : **4**

1) अचानक दोनों भाई एक– दूसरे से_____ गए।

2) शिक्षा हमें_____ और सजग बनाती है।

3) जीवन में_____ के बिना कुछ भी संभव नही है।

4) भागते – दौडते कर्मवीर_____ पहुँचा।

स]दिए गए पर्यायों में से सही उत्तर चुनकर लिखिए । **4**

1) चिडिया .....

क]घोंसले में चली गई ।
ख] डाल पर बैठ गई।
ग]चीं चीं करती उड गई ।

2) अगर खेती से फायदा न हुआ, तो .....

क] छोटा भाई व्यापार करेगा।।
ख]कोई दूसरा काम कर लेगा।
ग] खेती करना छोड देगा।

3) कर्मवीर ने विनम्रता से .....

क] रूपये लेने से मना कर दिया ।
ख] प्रश्न का उत्तर दिया ।
ग]अपना परिचय दिया।

4) तुम लोगों ने खेत तो खोद ही लिया है, ...

क]अब उसे यों ही छोड दो ।
ख]अब उसे पानी से भर दो ।
ग]अब उसमें बीज बो दो ।

द] निम्नलिखित वाक्य किसने – किससे कहे है ? **2**

1) "वह छोटा पौधा कहाँ गया?"

2) "तुम क्यों पानी भरने चली आई ?"

ल] सही विधान के सामने [√] का और गलत विधान के सामने [X] का निशान लगाओ। **1**

अ) चारों भाइयों ने हरिनाथ की सलाह नहीं मानी। [ ]

ब) छोटा भाई अकेला था। ☐

प्र 4. पठित कविता के आधार पर प्रश्नों के उत्तर एक वाक्य में लिखिए । **7**

लहराना सागर से सीखो,
आसमान– सा हृदय विशाल।
सहनशील बन धरती जैसे,
मिलजुल करते जाना काम।
जो चलना वह आगे बढता,
मेहनत कर पाता पद नाम।

प्र I निम्नलिखित प्रश्नों के उत्तर एक – एक पूर्ण वाक्य में लिखिए ।

अ) हमे सागर से क्सा सीखना चाहिए ? 1

ब) हमे किसके समान सहनशील बनना चाहिए ? 1

प्र II. रिक्त स्थानों की पूर्ति कीजिए : 1

अ) जो चलता है वह _____ बढता है।

ब) _____ कर पाता पद नाम।

प्र III. कविता में आए कोई दो गुणवाचक विशेषण चुनकर लिखिए : **2**

प्र IV. विरूद्धार्थी शब्द लिखिए। **2**

1) चलना 2) जाना

प्र. 5. अ] निम्नलिखित प्रश्नों के उत्तर एक – एक पूर्ण वाक्य में लिखिए । **5**

1) बरसात की बूँदें कैसे गाती हैं ?
2) अंत में बूँदें किसमें मिल जाती हैं ?
3) हमें कण – कण में क्या देखना चाहिए ?
4) हमारी बोली कैसी होनी चाहिए ?
5) हमें किसके समान आगे बढना है ?

ब] रिक्त स्थानों की पूर्ति कीजिए : **5**

1) यह आजादी हमें किसी से _____ में नहीं मिली है।

2) वीरों के बलिदान से ही हमारे भारत देश का _____ चमका है।

3) खेतों, बागों, मैदानों में _____ फैलाती बूँदे।

4) रिमझिम – रिमझिम गाती बूँदें _____ पर है आती बूँदे।

5) सबको _____ से करो प्रणाम।

स] दिए गए पर्यायों में से सही उत्तर चुनकर लिखिए । **2**

1) हमें कभी .....

क] अभ्यास नहीं करना है ।

ख] सहयोग नहीं करना है।
ग] विश्राम नहीं करना है ।

2) हमें सूरज के समान .....

क] ऊपर उठना है।
ख] मुस्कराना है।
ग] जगमगाना है।

द]सही विधान के सामने [√] का और गलत विधान के सामने [X] का निशान लगाओ। **1**

अ) देश की मिट्टी का कण–कण, वीरों को प्राण से प्यारा है। [ ]

ब) इस धरती पर गंगा–जमना जैसी अपवित्र नदियाँ बहती है । [ ]

प्र. 6.अ] समानार्थी शब्द लिखिए। (कोई दो) **2**

1) अचानक 2) क्षेत्र 3) उपाय

ब]विरूद्धार्थी शब्द लिखिए। (कोई दो) **2**

1) फायदा 2) बोध 3) वीर

स]लिंग बदलिए । (कोई दो) **2**

1) राजा 2) कवि 3) विद्वान

द]वचन बदलिए । (कोई दो) **2**

1) किताब 2) चोर 3) नाव

ल]रेखांकित संज्ञाओ के भेद लिखिए। (कोई दो) 2

1) भीड तितर – बितर हो गई।
2) चीटियाँ परिवार में रहती है।
3) रूई और ऊन से कपडे बनते हैं।

क] रेखांकित सर्वनाम के भेद लिखिए। (कोई दो) 2

1) जिसकी लाठी, उसकी भैंस।
2) कौन रो रहा है ?
3) लडका अपने–आप गिर पडा।

ख]रेखांकित विशेषण के भेद लिखिए। (कोई तीन) 3

1) साल में बारह महीने होते हैं।
2) दूधवाले से आधा लीटर दूध ले लो।
3) सुरेश मेहनती लडका है।
4) यह पुस्तक मेरी है।

प्र. 7. अपने मित्र को अपने जन्मदिन पर निमंत्रण देते हुए पत्र लिखिए। **5**

अथवा

तुम छात्रावास में कुशल हो, इसकी सूचना देते हुए अपने पिता जी को एक पत्र लिखिए।

प्र.8. अपठित गद्यखंण्ड के आधार पर दिए गए प्रश्नों के उत्तर लिखिए। **6**

रमण आठ साल का छोटा गरीब बालक था। उसकी माँ लोगों के घर का काम कर किसी तरह अपना और अपने बच्चे का पेट पालती थी।

एक दिन सुबह जब वह पाठशाला जा रहा था, तब पाठशाला के दरवाजे के बाहर उसे पैसों का एक बटुआ उठा लिया और खोलकर देखा तो उसमे सौ–सौ के कई नोट थे। एक पल तो उसने सोचा कि क्यों न इसे घर ले चलूँ और माँ के सारे कष्ट दूर कर दूँ। वह काफी देर तक सोच विचार करता रहा। आखिर में उसने वह बटुआ अपने विद्यालय के प्रधानाचार्य को दे दिया। प्रधानाचार्य रमण की ईमानदारी पर बहुत खुश हुए। बटुए में उसके मालिक का पता और फोन नंबर था। प्रधानाचार्य ने तुरंत उस आदमी को फोन किया तो पता चला कि वह शहर के बडे रईस सेठ का बटुआ था। जब सेठ जी बटुआ लेने आए तो वे रमण की ईमानदारी से खुश होकर इनाम के तौर पर कुछ रूपए देना चाहे। किंतु उसने लेने से इनकार कर दिया।

किंतु उसकी इमानदारी की कद्र करते हुए उन्होने रमण की पढाई का खर्च उठाकर उसकी सहायता की। पढ–लिखकर रमण आज बहुत बडा आदमी बन गया।

निम्नलिखित प्रश्नों के उत्तर एक – एक पूर्ण वाक्य में लिखिए ।

1) रमण की माँ क्या काम करती थी ?
2) पाठशाला के दरवाजे पर रमण को क्या मिला ?
3) प्रधानाचार्य क्यों खुश हुए ?
4) बटुआ किसका था ?
5) सेठ जी ने किस प्रकार रमण की सहायता की ?
6) इस कहानी से हमें क्या सीख मिलती है ?

प्र. 9. निम्नलिखित विषयों में से किसी एक विषय पर आठ – दस पंक्तियों में निबंध लिखिए। ***8***

1) वृक्ष हमारे मित्र
2) प्रिय राष्टीय त्योहार
3) प्रिय खेल

शुभकामनाएँ

ठाकुर विदया मंदिर हायस्कूल ॲण्ड ज्युनियर कॉलेज
द्वितीय सत्र परीक्षा – **2016-17**

विषय – मराठी | गुण – **80**
दिनांक : **11 .02 . 2017** | इयत्ता – पाचवी | वेळ – **2** तास **45** मि.

प्र. 1ला. अ) खालील उतारा वाचून प्रश्नांची उत्तरे लिहा

एक पिशवी हातात धरल्यावर मला समजले, त्या ओझ्याने आईचे हात लालेलाल झाले होते. "एवढया सामानाला किती रूपये लागले गं आई ?" मी विचारले. "किती रूपये लागले असावेत ?" आईने उलट प्रश्न केला. मी सांगितलेली रक्कम एकून आई हसू लागली अन् म्हणाली, "वा रे तुझं व्यवहार ज्ञान! वस्तूंचे भाव गगनाला भिडलेत. आहेस कुठे तू ? जरा बाजारात फिरत जा, दुकानात जात जा." मलाही ते पटले. बोलत बोलत आम्ही घरी पोहचलो.

तिने पिशवी खाली ठेवली 'हुश्श' केले. बराच वेळ ती स्वतःचे हात दाबत होती. "आई, तू दर महिन्याला एवढं एकटीच ओझं घेऊन येतेस ?" मी तिला काळजीने विचारले. "हो रे, आज तू भेटलास. खूप बरं वाटलं. माझं काम हलक झालं." आई मनापासून बोलत होती. ती खूप दमली होती.

अ) खालील प्रश्नांची उत्तरे लिहा. **2**

1) आई का हसू लागली ?
2) आईच्या हात कशामुळे लालेलाल झाले होते ?

ब) कोण कोणास म्हणाले, ते लिहा . **2**

1) " वस्तूंचे भाव गगनाला भिडलेत."
2) " माझ काम हलक झालं "

क) रिकाम्या जागा भरा. **2**

1) तिने पिशवी खाली ठेवली आणि _____ केले.
2) माझं _____ वाढेल.

आ) खालील उतारा वाचून प्रश्नांची उत्तरे लिहा.

"अगं, हया पत्राची एक गंमत आहे. बघ तू!" रेश्मा म्हणाली. तिने मेणबत्तीच्या ज्योतीवर ते पत्र धरले. ज्योतीची उष्णता त्या पत्राला मिळाली. त्यावर अक्षरे दिसू लागली. मायाने आनंदाने टाळया वाजवल्या. तिने पत्र वाचले. तिला खूप आनंद झाला. मायाने रेश्माला विचारले, " काय गं, आता कशी काय पत्रावरची अक्षरं दिसू लागली ?"

"अगं माया, ऐक. लिंबाच्या रसाचा उपयोग करून कागदावर लिहितात. लिहिलेले सुकल्यावर कागद कोरा दिसतो. तो कागद उष्णतेवर धरल्यास त्यावरील अक्षरे पुन्हा दिसू लागतात. आणि आपल्याला ती अक्षरे वाचता येतात." रेश्माने मायाला को या पत्राचे गुपित सांगितले. हे एकून माया आश्चर्यचकित झाली.

प्रश्न :

अ) खालील प्रश्नांची उत्तरे लिहा. **4**

1) मायाने आनंदाने टाळया का वाजवल्या ?
2) कोरे पत्र लिहीण्यासाठी कशाचा उपयोग करतात ?
3) रेश्माने मायाला कोणते गुपित सांगितले ?
4) पत्रावरील अक्षरे कशी दिसू लागली ?

ब) कोण कोणास म्हणाले ? **2**

1) " अगं, हया पत्राची गंमत आहे."
2) " आता कशी काय पत्रावरची अक्षरं दिसू लागली ?"

क) रिकाम्या जागा भरा. **1**

1) ज्योतीची _____ त्या पत्राला मिळाली.

इ) खालील उतारा वाचून प्रश्नांची उत्तरे लिहा

मी शिवानी. पाचवीत शिकते. माझे कुटुंब छोटेसेच आहे. आई, बाबा, भाऊ शिवराज आणि मी. आई घरची सगळी कामे स्वतःच करते आणि आम्ही तिला मदत करतो. एकदा आईने कपडे घऊन वाळत घातले. कपडे वाळल्यानंतर भाऊने त्यांच्या घडया करून टेबलावर ठेवले.

सायेकाळी पाच वाजता बाबा बाहेरून आले. त्यांनी आईजवळ पैसे दिले. ते तिला ठेवायला सांगितले. आई कामाच्या घाईत होती. तिने पैसे टेबलावर घडया घातलेल्या कपडयांत ठेवले.

प्रश्न :

अ) खालील प्रश्नांची उत्तरे लिहा. **3**

1) शिवानीच्या कुटुंबात कोण कोण होते ?
2) आईने पैसे कोठे ठेवले ?
3) बाबां किती वाजता घरी आले ?

ब) कोण ते लिहा. **2**

1) कपडयाच्या घडया घालणारा –
2) आईला पैसे देणारे –

क) रिकाम्या जागा भरा. **2**

1) आई घरची सगळी कामे _____ करते.
2) आई कामाच्या _____ होती .

प्र. 2 रा अ) खालील कविता वाचून प्रश्नांची उत्तरे लिहा.

ओसाड, उजाड जागा,
होतील सुंदर बागा,
शेतांना, मळयांना, फुलांना, फळांना,
नवीन बहार देऊ.
मोकळया आभाळी जाऊ,
मोकळया गळयाने गाऊ,
निर्मळ मनाने, आनंदभराने,
आनंद देऊ अन् घेऊ.
प्रेमाने एकत्र राहू,
नवीन जीवन पाहू,
अनेक देशांचे, भाषांचे, वेशांचे
अनेक एकच होऊ.

– वसंत बापट

प्रश्न :

क) खालील प्रश्नांची एका वाक्यात उत्तरे लिहा. **5**

1) बहीणभाऊ कोणाला नवीन बहार देणार आहेत ?
2) बहीणभाऊ कोठे जाणार आहेत ?
3) बहीणभाऊ कसे एकत्र राहतील ?
4) बहीणभाऊ कशाप्रकारे आनंद देतील अन् घेतील ?
5) बहीणभाऊ बागा कोठे फुलविणार आहेत ?
5) बहीणभाऊ ओसाड, उजाड जागेत काय करणार आहेत ?

ख) कवितेच्या ओळी पूर्ण करा. **1**

निर्मळ .....

..... अन् घेऊ

आ) खालील कविता वाचून प्रश्नांची उत्तरे लिहा.

सुर्यापासुन रंग घेउया
चंद्रापासुन शांती,
चमचमणा या ता यापासुन
दिव्य घेउया कांती.

फुलापासुनी गंध घेउया
कोकीळाकडुन गाणे,
झुळझुळणा या झ यापासुनी
घेऊ नवे तराणे.
झाडांपासुनी घेऊ सावली
मातीपासुनी जगणे,
गडगडणा या ढगांपासुनी
घेऊ जीवनगाणे

—निलम माणगावे.

प्रश्न :

अ) खालील प्रश्नांची एका वाक्यात उत्तरे लिहा. **4**

1) सुर्यापासून आपणास काय घेता येईल ?
2) शांती आपणास कोणापासून घेता येईल ?
3) वरील कवितेचे कवी कोण आहेत ?
4) आपणास झाडांपासून काय घेता येईल ?

ब) रिकाम्या जागा भरा. **2**

1) _____ ता यापासुन 2) _____ गंध घेउया

_____ घेउया कांती. _____ गाणे,

इ) खालील कविता वाचून प्रश्नांची उत्तरे लिहा.

पत्ता तुमचा नव्हता काल
कोठूनि आला? सांगा नाव
धो धो पाउस पडला फार
तुडुंब भरला पहा तलाव
सुरू जाहली अमुची नाव
आणिक तुमची डराव डराव !
बटबटीत डोळयांचे ध्यान
विचित्र तुमचे दिसते राव !
सांगा तुमच्या मनात काय ?
ही घ्या छत्री, ही घ्या नाव.

— ग. ह. पाटील.

प्रश्न :

क) खालील प्रश्नांची एका वाक्यात उत्तरे लिहा. **5**

1) तलाव का भरला आहे ?
2) बेडकाचे डोळे कसे आहेत ?
3) बेडकाचे ध्यान कसे दिसते ?
4) मुलगी बेडकाला काय देते ?
5) वरील कविता कोणी लिहिली बाहे ?

ब) कविता पूर्ण करा. **1**

1) पत्ता _____

_____ सांगा नाव.

प्र ३रा अ) बँकेत चालणा या व्यवहारांपुढे √ अशी खूण करा. बँकेत होत नसलेल्या व्यवहारापुढे x अशी खूण करा. **3**

1) पैसे भरणे ☐ 2) पत्र टाकणे ☐

3) चेक देणे ☐ 4) मनिऑर्डर करणे ☐

5) दागिने सुरक्षित ठेवणे ☐ 6) कर्ज घेणे ☐

ब) खालील वाक्यप्रचार आणि त्यांचे अर्थ त्यांच्या जोडया लावा. **2**

अ गट	**ब गट**
1) कावरीबावरी होणे	अ) गोंधळून जाणे
2) कामात गढून जाणे	आ) कामात मग्न होणे
	इ) खूप महाग होणे

क) खालील शब्दांना समानार्थी शब्द लिहा. (कोणतेही चार) **4**

1) गुपित – 2) प्रेम – 3) भाऊ –

4) नदी – 5) ढग – 6) निरीक्षण –

ड) खालील शब्दांचे विरूद्धार्थी शब्द लिहा. (कोणतेही चार) **4**

1) छोटेसे x 2) फुलणे x 3) ऊन x

4) शांती x 5) तुझी x 6) आनंद x

इ) खालील शब्दांचे लिंग बदला.(कोणतेही तीन) **3**

1) आई – 2) काका – 3) चिमणा – 4) पोपट –

ई) खालील शब्दांचे वचन बदला.(कोणतेही तीन) **3**

1) झाड – 2) कावळा – 3) मुलगा – 4) शाळा –

उ) खालील वाक्य शुध्द करून पुन्हा लिहा. **1**

1) मि सपाट मयदानी भागात येते.

ऊ) खालील वाक्यात विरामचिन्हे घालून वाक्य पुन्हा लिहा. **1**

1) बाई याला आमराई का म्हणायचे

प्र. ४था अ) खालील वाक्यातील नामे ओळखा. **2**

1) अमय पतंग उडवतो.

2) लीलाने फुलं आणली.

ब) खालील वाक्यातील सर्वनामे ओळखा. **2**

1) मी हे पुस्तक विकत घेतले.

2) त्यांनी तुला खाऊ दिला ?

क) खालील वाक्यातील विशेषणे ओळखा. **2**

1) शामला खूप भूक लागली होती.

2) हया झाडाला पिवळी फुले लागतात.

ड) खालील वाक्यातील कियापदे ओळखा. **2**

1) पक्षी पानांतून बाहेर आले.

2) मारियाने आकाशाकडे पाहिले.

प्र.5वा. खालील पैकी कोणत्याही एका विषयावर निबंध लिहा. **8**

1) माझा आवडता सण – पोळा 2) माझी शाळा

3) माझा आवडता प्राणी 4) माझी आजी

प्र. 6वा. खालील उतारा वाचून प्रश्नांची उत्तरे लिहा

आमच्या गावाचं नाव रामपूर आहे. तिथे आमचे खूप जूने घर आहे. आमचे हे घर साधे मातीचे आहे. तरीही आम्हांला हे घर खूप आवडते. प्रत्येक सुट्टीत आम्ही सगळेजण गावी जातो. हे घर खूप मोठे आहे. घरापुढे मोठे अंगण आहे. अंगणात फळझाडे, फूलझाडे आहेत. अंगणात मोठी विहिर सुद्धा आहे. आम्ही रात्री सगळेजण अंगणात बसून गप्पा मारतो. रात्री अंगणात खूप छान चंद्रप्रकाश पडलेला असतो.

प्रश्न :

1) गावाचं नाव काय आहे ? 1

2) विहिर कोठे आहे ? 1

3) घर कसले आहे ? 1

4) सगळेजण गावी कधी जातात ? 1

5) रात्री अंगणात काय असते ? 1

हार्दिक शुभेच्छा

Thakur Educational Trust's (Regd)
THAKUR VIDYA MANDIR HIGH SCHOOL & JUNIOR COLLEGE
II Terminal Examination 2016-17
Subject: EVS - II

Std: V | Marks: 32

Date: 04.02.2017 | Time: 1:30hrs.

QI A) Fill in the blanks : **(5)**

1) _____ are the most evolved animals among vertebrates.
2) _____ is a science that studies heredity.
3) The _____ brought about a revolution in the technique of making tools.
4) The change in _____ pattern enabled the groups of the Homo sapiens to roam to faraway regions.
5) The houses at the beginning of the New Stone Age were made of _____.

B) Match the columns : **(5)**

A	B
1) Dinosaur	i) percussion technique
2) Old Stone Age	ii) Cro-Magnon man in Europe
3) Animal hides	iii) domesticated in the Middle Stone Age
4) Dog	iv) terrible lizard
5) Homo Sapiens	v) used to erect tents

C) State whether the following statements are True or False. **(4)**

1) The farmers were entrusted with the responsibility of protection of the village.
2) Hunting became the secondary activity in the New Stone Age.
3) Charles Darwin gave the first systematic explanation of the concept of evolution.
4) Homo habilis means intelligent or intellectual man.

Q II A) Answer the following questions in one sentence each : **(8)**

1) What is heredity?
2) What physical changes came about in the Homo sapiens sapiens?
3) What is animal husbandry?
4) Why did the Neanderthals live in caves?
5) For which activities did the Homo Sapiens need light - weight and durable tools?
6) What are reptiles?
7) Where did the first human appear?
8) What is the meaning of evolution?

B) Give Reasons : **(6)**

1) The Homo sapiens stayed in one place over a longer period of time.
2) The tools made in the Old Stone Age were crude.
3) Village settlements emerged in the New Stone Age.

Q III. Answer the following questions in brief : **(4)**

1) What are the three main steps in the process of domesticating a wild animal?
2) How did man use the percussion technique?

All the best